Unit 3 Module 5.1 Parent Function **Name: _____**

<u>DIRECTIONS</u>: Write answers in the space provided.

Equation	Parent Function	Domain	Range	Graph
1. $y = c$				
2. $y = x$				
3. $y = \|x\|$				
4. $y = x^2$				
5. $y = \sqrt{x}$				

Equation	Parent Function	Domain	Range	Graph
6. $f(x) = x^3$				
7. $(x) = \sqrt[3]{x}$				
8. $f(x = \left(\frac{1}{b}\right)^x$				
9. $f(x) = b^x$				